werkboekje

+ rekenen -

dino's

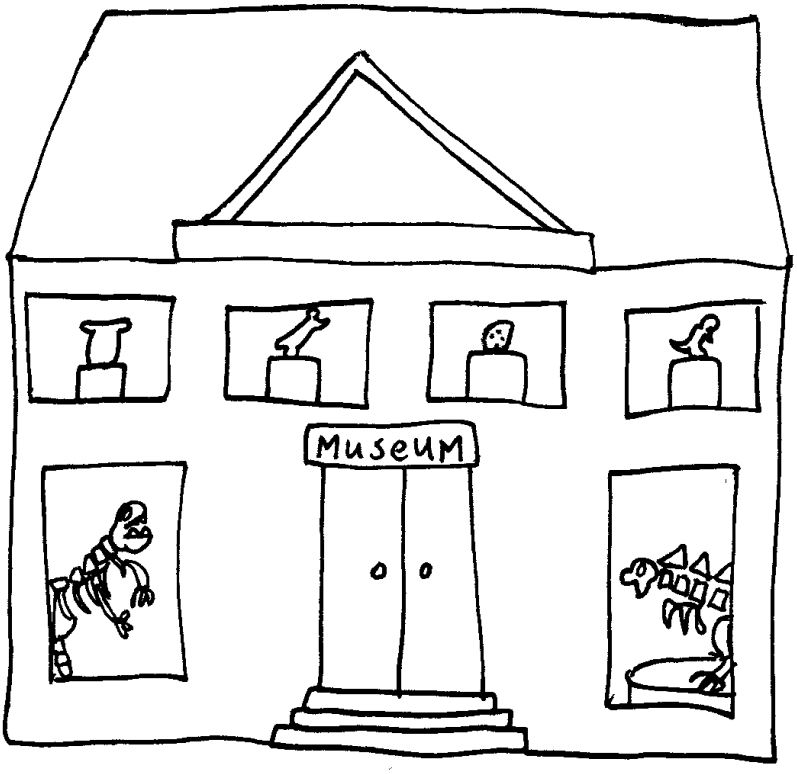

naam:_____

© www.juf-milou.nl

Teken 1 minder.

	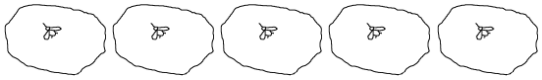
	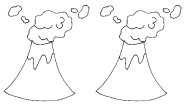
	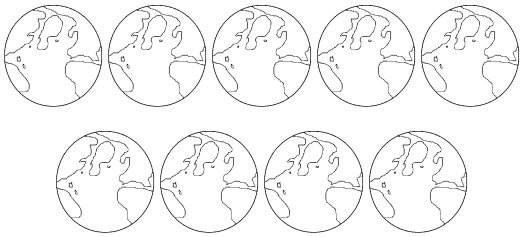
	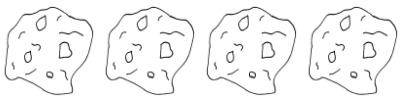
	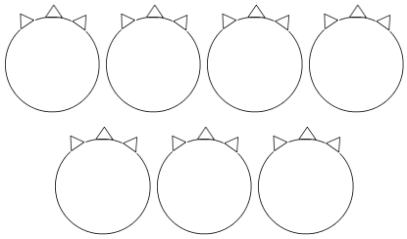

© www.juf-milou.nl

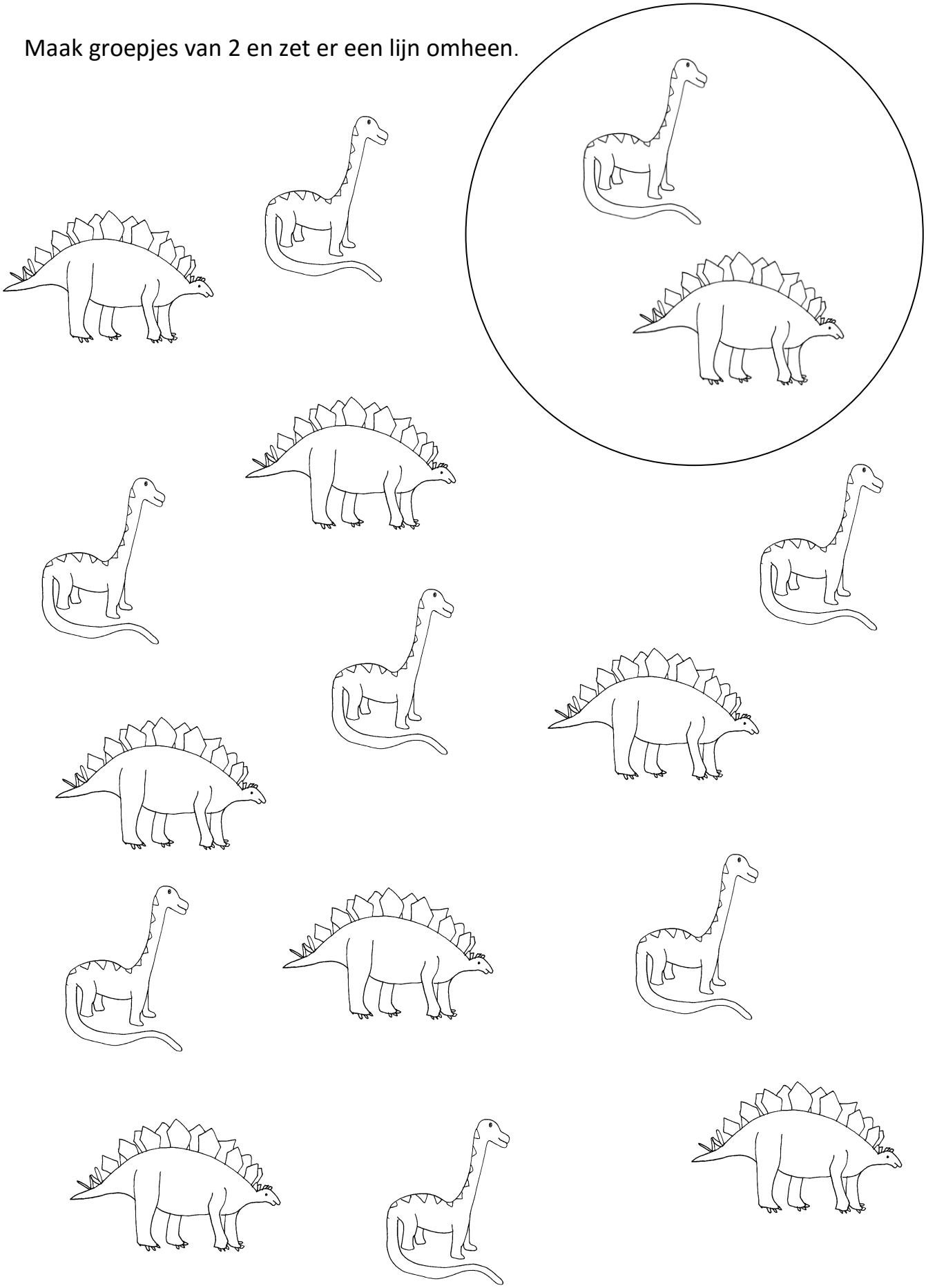

Maak groepjes van 2 en zet er een lijn omheen.

© www.juf-milou.nl

Hoeveel zijn het er samen?

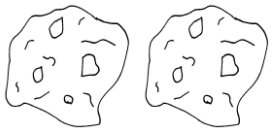	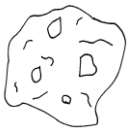	1 2 3 4 5 6 7 8
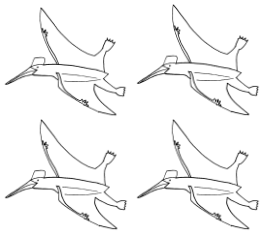	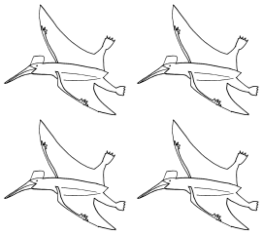	1 2 3 4 5 6 7 8
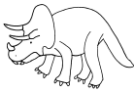	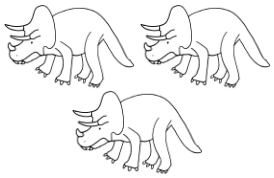	1 2 3 4 5 6 7 8
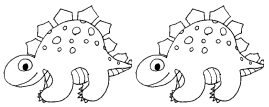	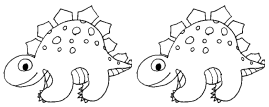	1 2 3 4 5 6 7 8
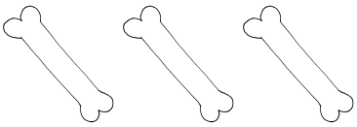	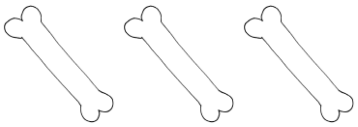	1 2 3 4 5 6 7 8
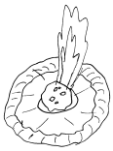	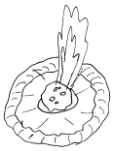	1 2 3 4 5 6 7 8
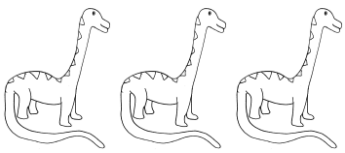	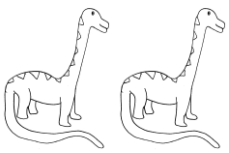	1 2 3 4 5 6 7 8

© www.juf-milou.nl

Teken steeds evenveel.

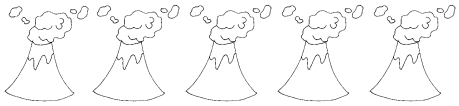	
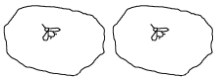	
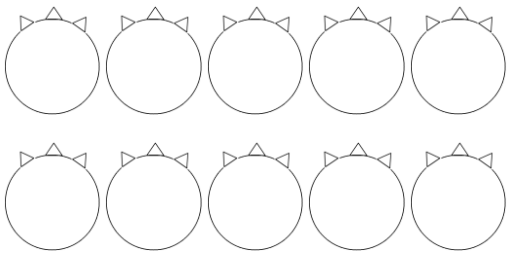	
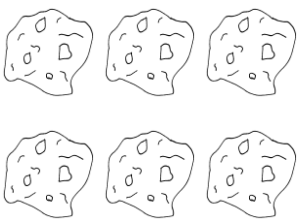	
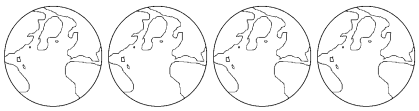	

© www.juf-milou.nl

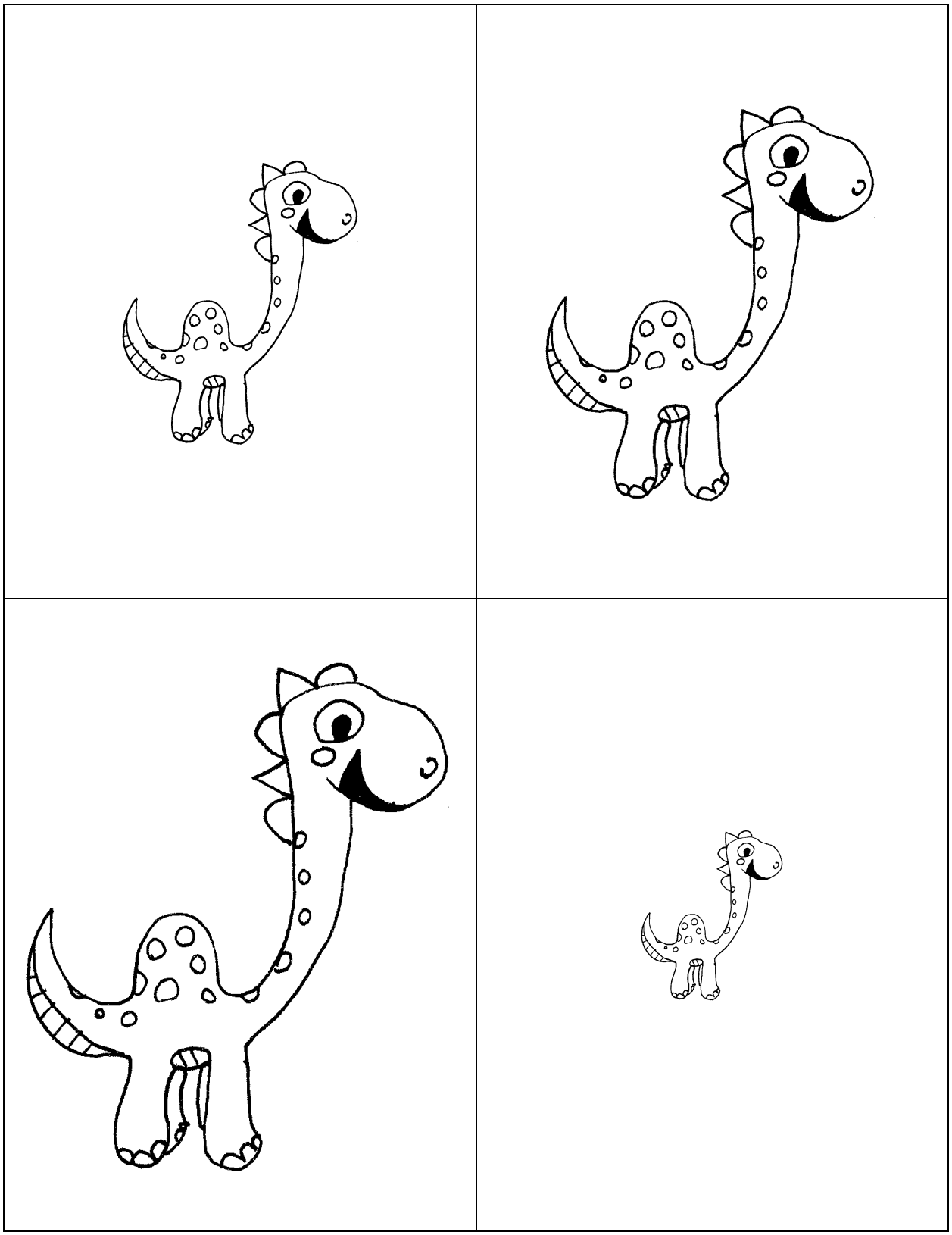

Plak de plaatjes van klein naar groot.

© www.juf-milou.nl